Name: _____ Date: _____

Phases of the Moon

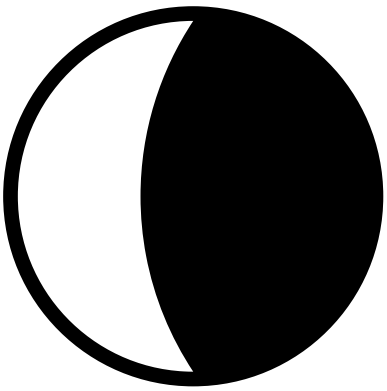

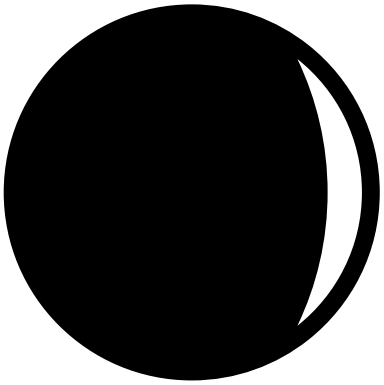

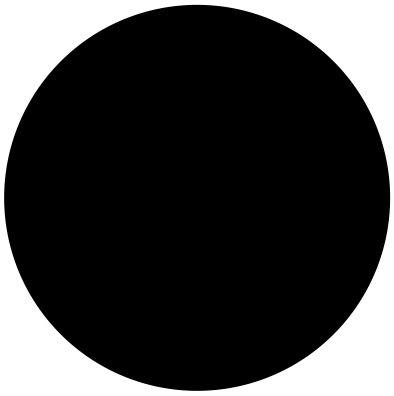

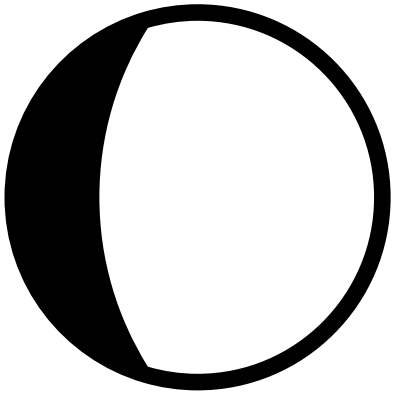

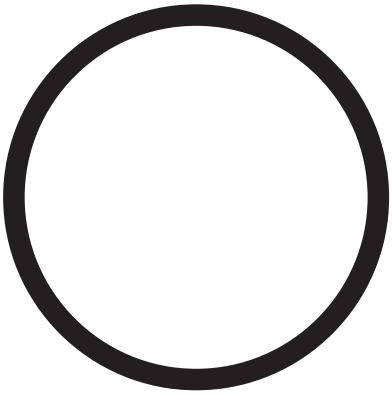

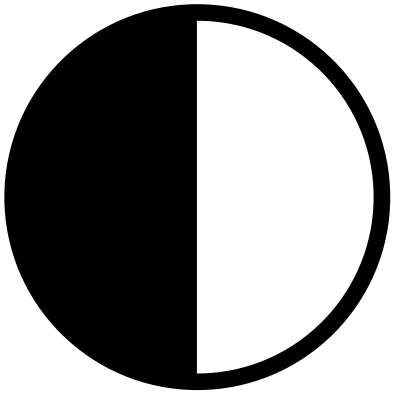

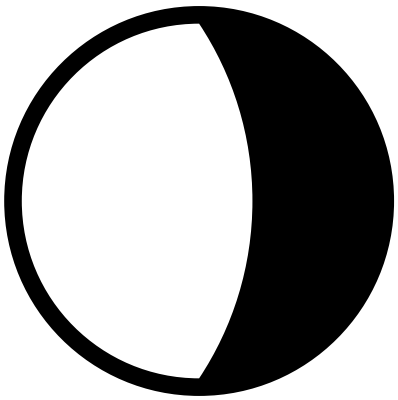

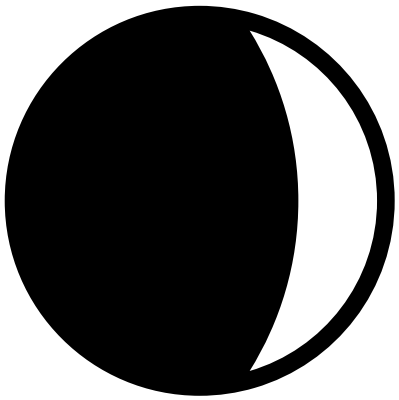

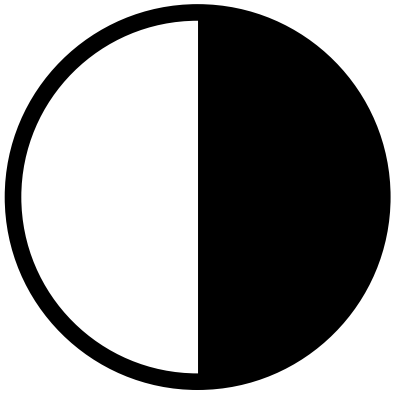

Write which phase of the moon is shown.

little learning ideas

Name: **Answer Key** Date: _____

Phases of the Moon

Write which phase of the moon is shown.

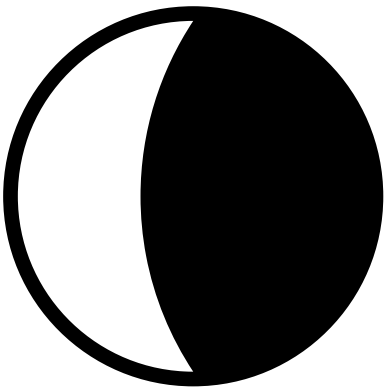

waning crescent

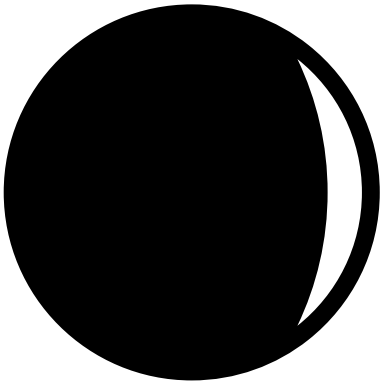

waxing crescent

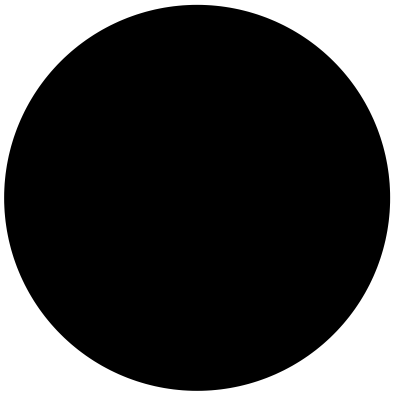

new moon

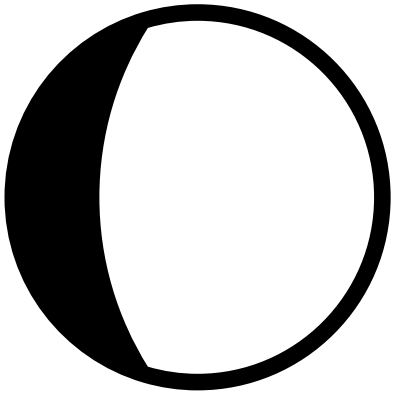

waxing gibbous

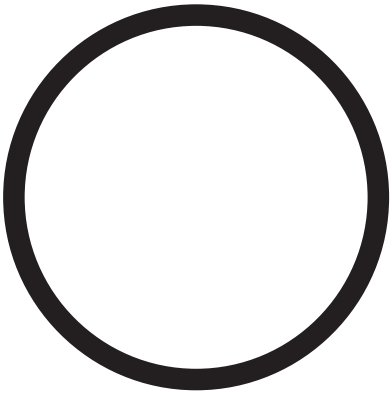

full moon

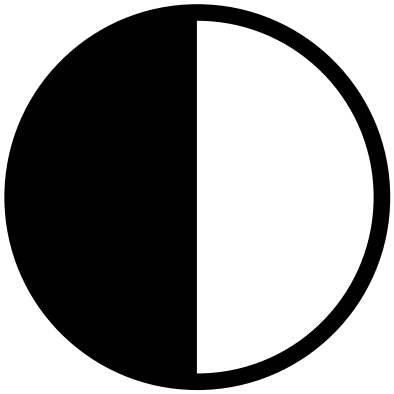

first quarter

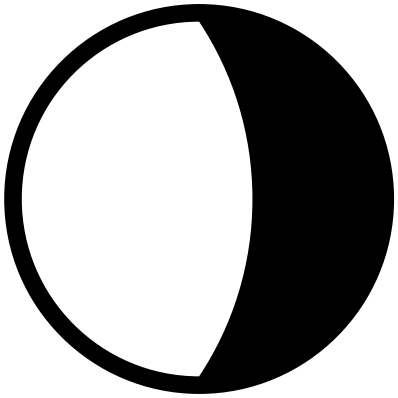

waning gibbous

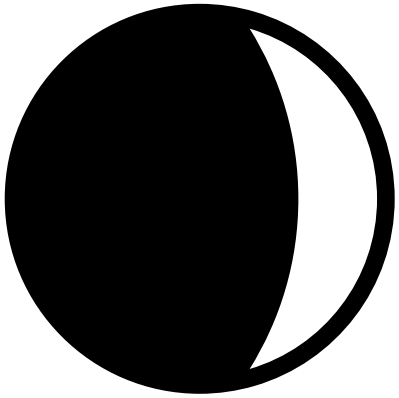

waxing crescent

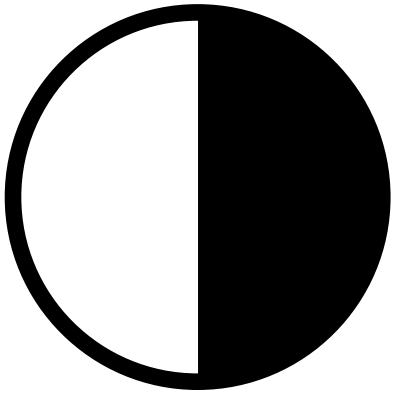

last quarter

little learning ideas